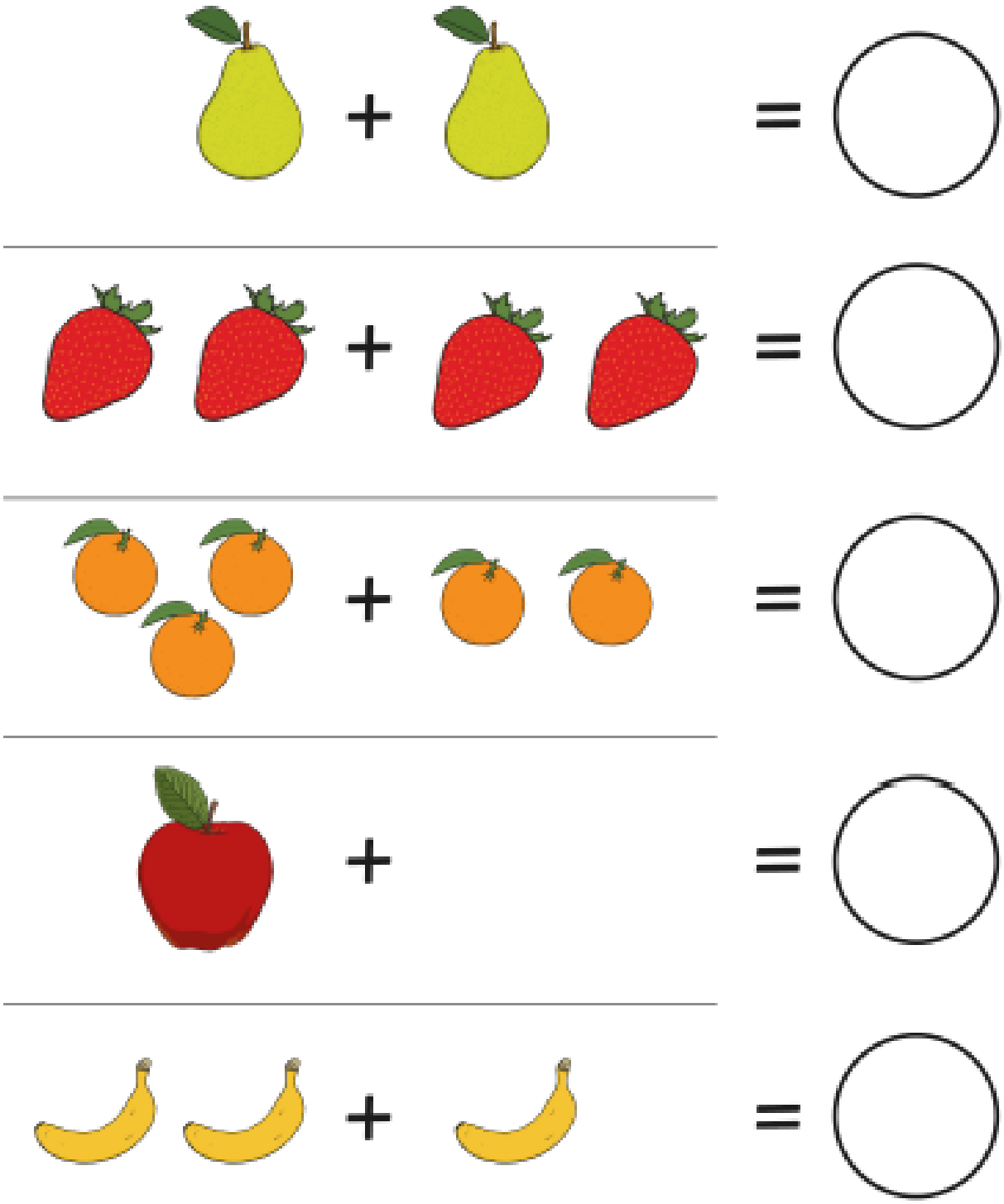

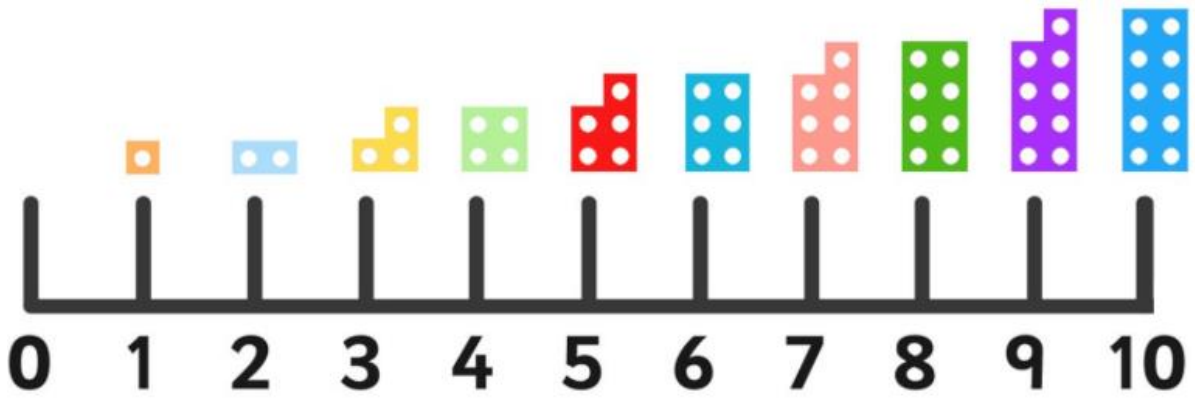

Count and add. Write the answers in the circle.