Data Handling
Challenge Cards

Data Handling Challenge 1

What type of graph is this?

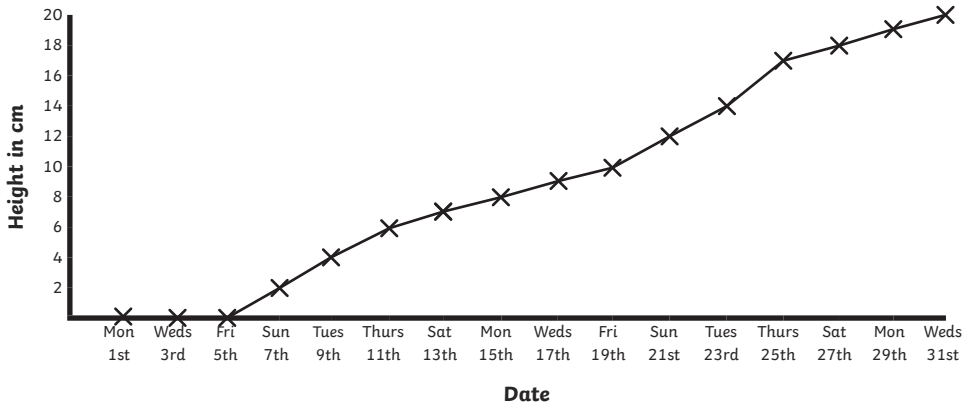
Height in cm
20
18
16
14
12
10
8
6
4
2
Mon 1st
Weds 3rd
Fri 5th
Sun 7th
Tues 9th
Thurs 11th
Sat 13th
Mon 15th
Weds 17th
Fri 19th
Sun 21st
Tues 23rd
Thurs 25th
Sat 27th
Mon 29th
Weds 31st
Date</th>

twinkl.com

Data Handling Challenge 2

What type of chart is this?

Type of Transport	Number Seen
Bicycle	𝍸 𝍸 𝍸 𝍸 𝍸
Car	𝍸 𝍸 𝍸 𝍸 𝍸 𝍸 𝍸 𝍸 𝍸
Train	𝍸
Aeroplane	𝍸 𝍸
Bus	𝍸 𝍸 𝍸
Lorry	𝍸 𝍸 𝍸 𝍸

twinkl.com

Data Handling Challenge 3

What type of chart is this?

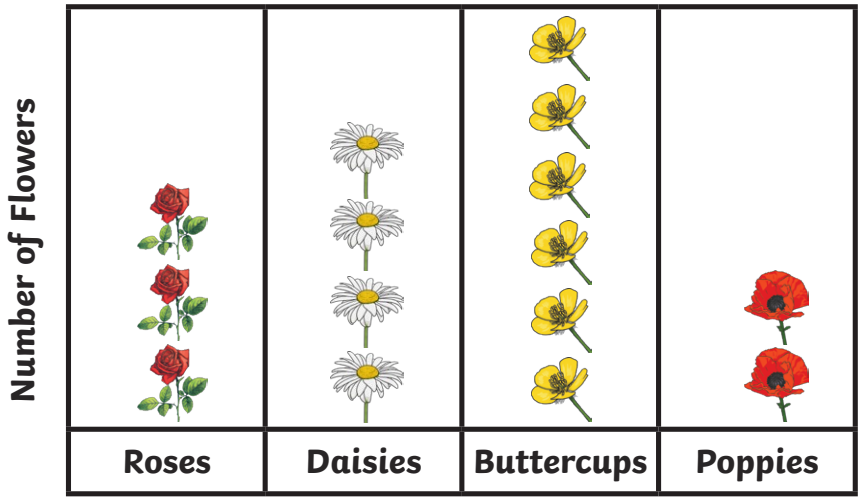

twinkl.com

Data Handling Challenge 4

What type of chart is this?

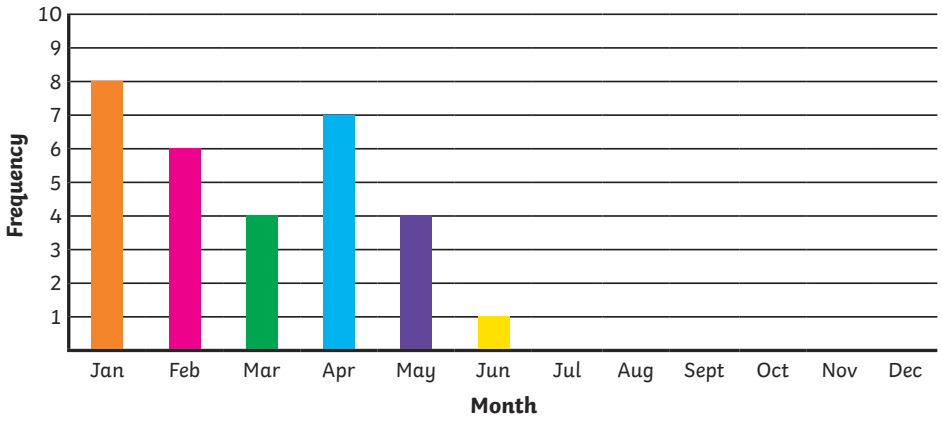

twinkl.com

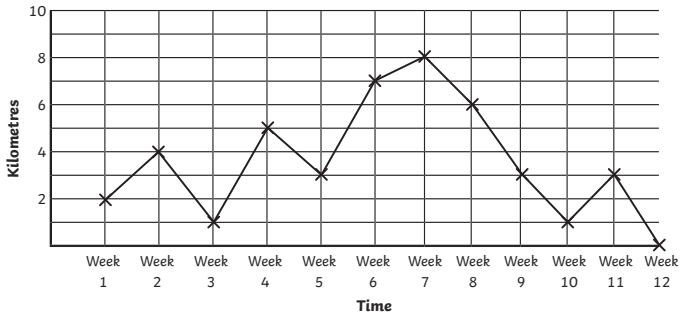

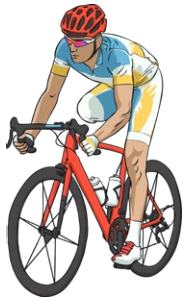

Data Handling Challenge 5

This is a graph showing the kilometres travelled over a period of time while riding a bike.

What is the difference between the distance most travelled and the distance least travelled?

twinkl.com

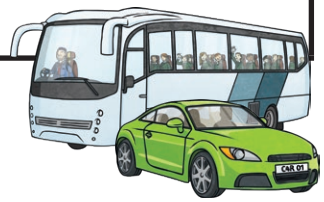

Data Handling Challenge 6

This is a tally chart showing how pupils in a class get to school.

Type of Transport	Number Seen
Bicycle	𝍸 𝍸 𝍸
Car	𝍸 𝍸 𝍸 𝍸 𝍸 𝍸
Train	||||
Bus	𝍸 𝍸 |||

How many people travel by car and bus?

twinkl.com

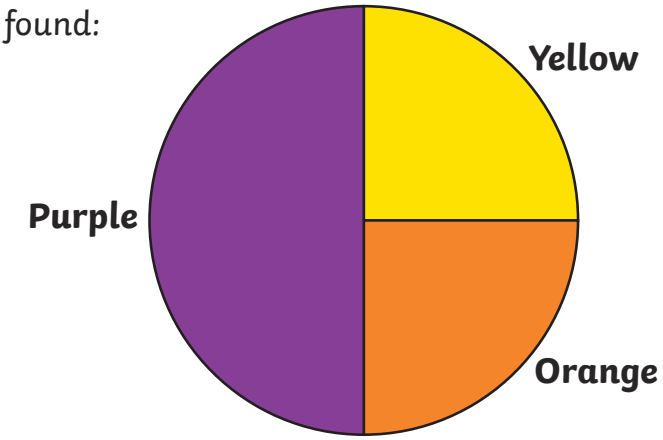

Data Handling Challenge 7

What type of chart is this?

What colour is the next flower found **most likely** to be?

Flowers found:

twinkl.com

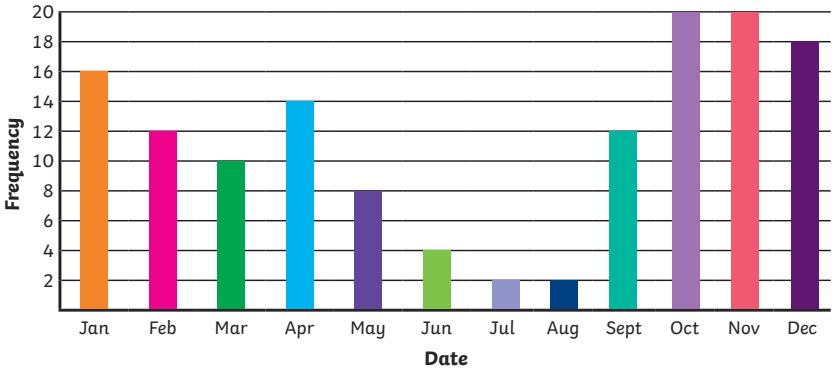

Data Handling Challenge 8

This shows how many people visited a skiing chalet throughout the year.

How many people visited **altogether** in the **2 busiest months**?

twinkl.com

twinkl.com

twinkl.com

twinkl.com